Cambridge International Examinations
Cambridge International General Certificate of Secondary Education

CO-ORDINATED SCIENCES **0654/13**

Paper 1 Multiple Choice **October/November 2015**

45 minutes

Additional Materials: Multiple Choice Answer Sheet
Soft clean eraser
Soft pencil (type B or HB is recommended)

READ THESE INSTRUCTIONS FIRST

Write in soft pencil.
Do not use staples, paper clips, glue or correction fluid.
Write your name, Centre number and candidate number on the Answer Sheet in the spaces provided unless this has been done for you.
DO **NOT** WRITE IN ANY BARCODES.

There are **forty** questions on this paper. Answer **all** questions. For each question there are four possible answers **A**, **B**, **C** and **D**.
Choose the **one** you consider correct and record your choice in **soft pencil** on the separate Answer Sheet.

Read the instructions on the Answer Sheet very carefully.

Each correct answer will score one mark. A mark will not be deducted for a wrong answer.
Any rough working should be done in this booklet.
A copy of the Periodic Table is printed on page 20.
Electronic calculators may be used.

This document consists of **18** printed pages and **2** blank pages.

© UCLES 2015

https://xtremepape.rs/

1 Which chemical is found in a plant cell but **not** in an animal cell?

A glucose

B glycogen

C protein

D starch

2 What must be present for diffusion to occur?

	concentration gradient	random movement of molecules	solvent
A	✓	✓	✓
B	✓	✓	✗
C	✓	✗	✓
D	✗	✓	✓

3

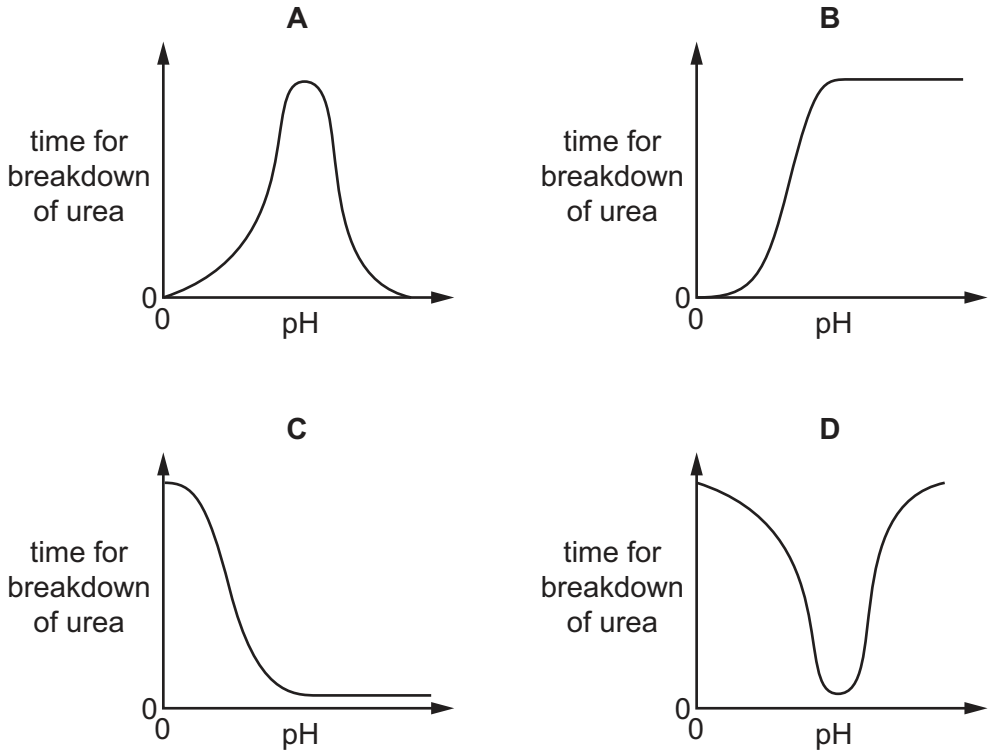

Which graph shows the effect of pH on the time taken for the breakdown of urea by enzymes?

https://xtremepape.rs/

4

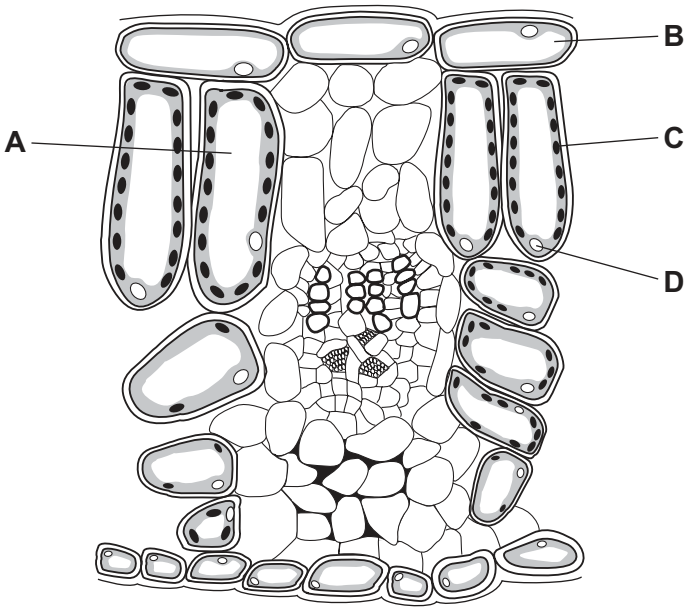

The diagram shows a section through a leaf.

Where are carbohydrates made?

https://xtremepape.rs/

5

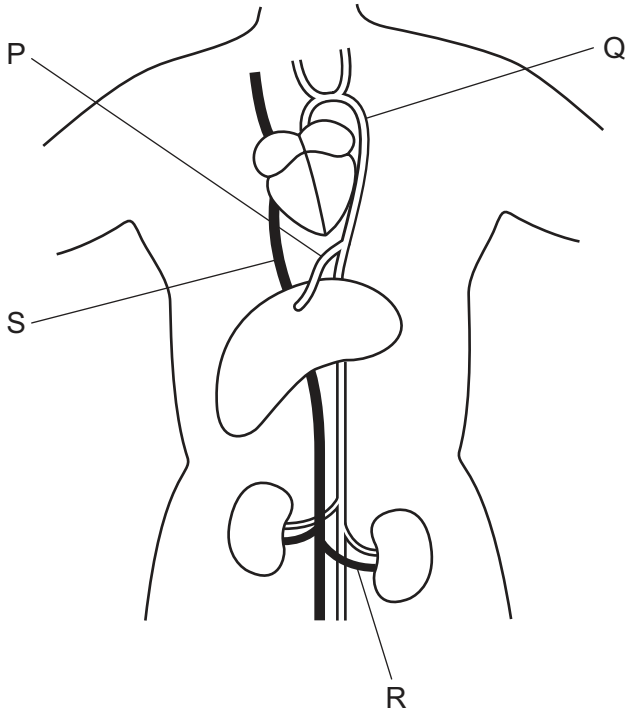

The diagram shows the heart, liver and kidneys with connecting blood vessels.

What are the labelled blood vessels?

	aorta	hepatic artery	vena cava	renal vein
A	Q	P	S	R
B	Q	R	S	P
C	S	P	Q	R
D	S	R	Q	P

6

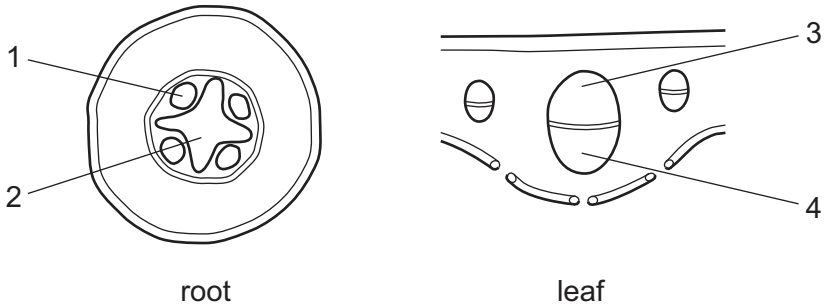

The diagram shows sections through a plant root and a leaf.

Which tissues are phloem?

A 1 and 3 **B** 1 and 4 **C** 2 and 3 **D** 2 and 4

https://xtremepape.rs/

7 Which part of the alimentary canal is in the form of a coiled tube?

A oesophagus

B pancreas

C rectum

D small intestine

8 What is the definition of homeostasis?

A controlling body temperature

B controlling responses to stimuli

C maintaining a constant external environment

D maintaining a constant internal environment

9 What happens when the body temperature falls below normal?

A Arterioles (small arteries) supplying the skin constrict (become narrower).

B Arterioles (small arteries) supplying the skin dilate (become wider).

C Capillaries move towards the skin surface.

D Capillaries move away from the skin surface.

10

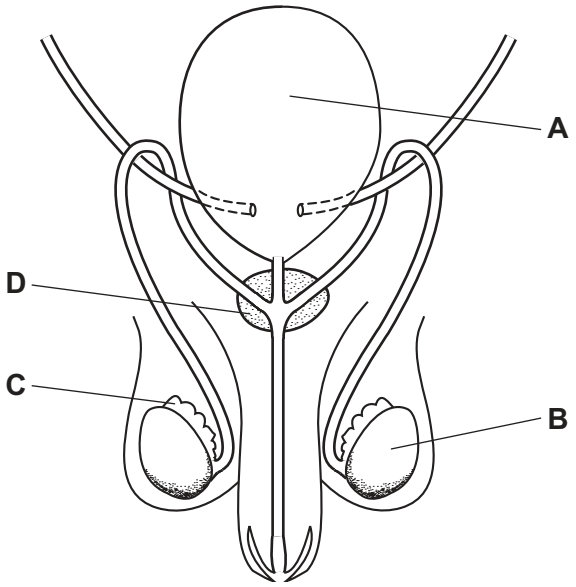

The diagram shows the male reproductive system.

Which structure produces the hormones that control adolescence?

https://xtremepape.rs/

11 Which statement about flowers is correct?

A The anther and stigma are parts of the carpel.

B The anther and stigma are parts of the stamen.

C The ovary and stigma are parts of the carpel.

D The ovary and stigma are parts of the stamen.

12 The diagram shows a food chain.

beech tree → insect → shrew → owl

Which statement is correct?

A The beech tree is a consumer.

B The insect is a producer.

C The owl is a carnivore.

D The shrew is a herbivore.

13

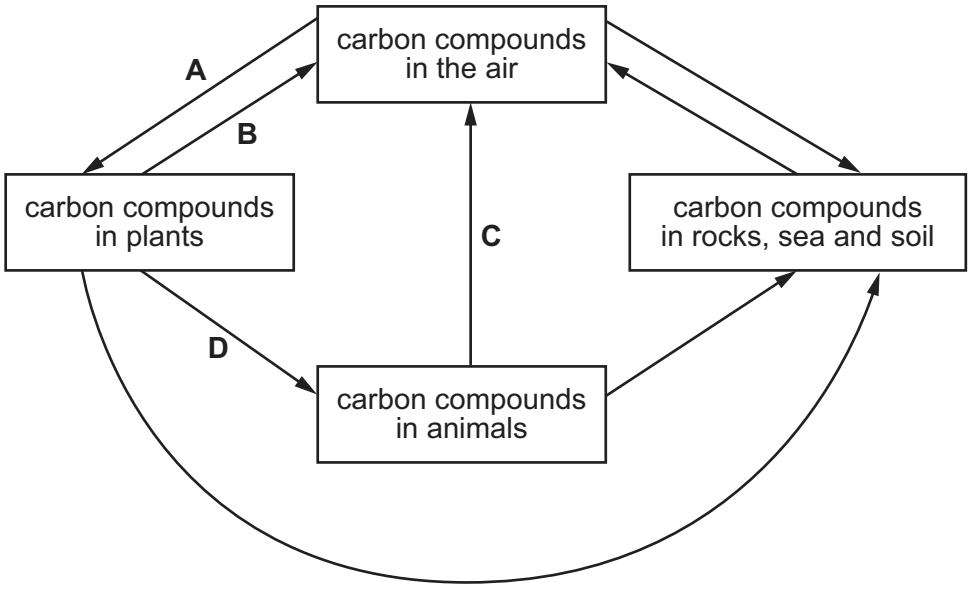

The diagram shows part of the carbon cycle.

Which arrow shows respiration by plants?

https://xtremepape.rs/

14

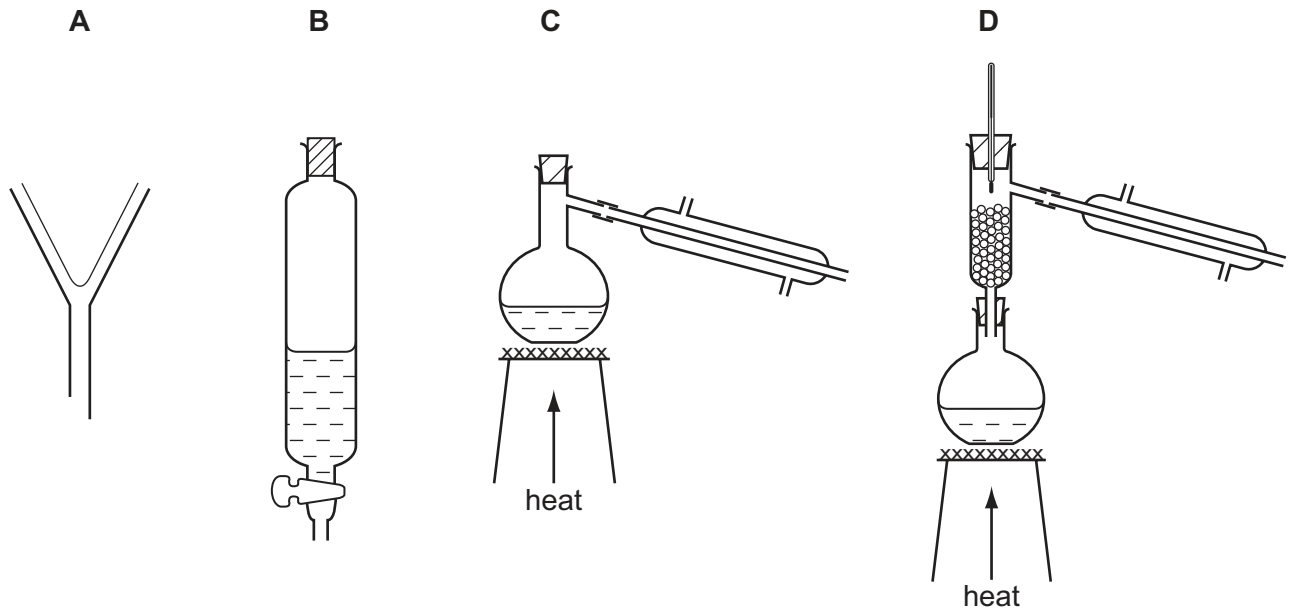

Hexane and octane are liquid hydrocarbons that mix together.

Which method is used to separate a mixture of these two liquids?

15

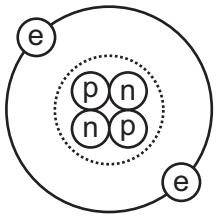

The diagram shows a helium atom.

Which particles in the helium atom have approximately the same mass?

A electron and proton only

B electron and neutron only

C proton and neutron only

D electron, proton and neutron

16

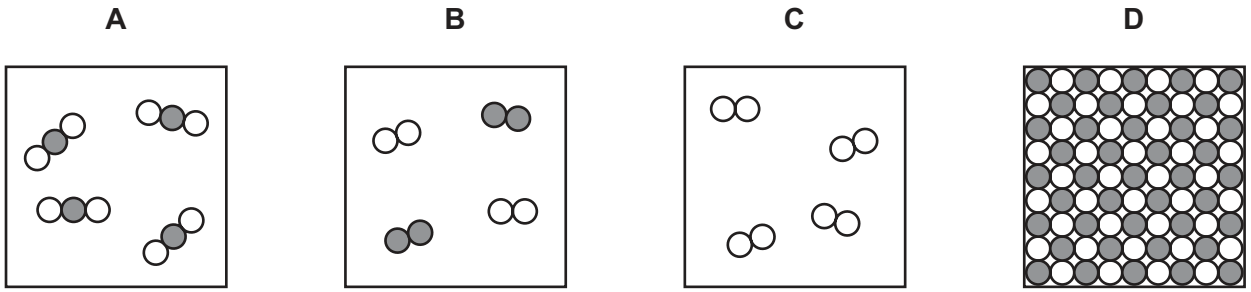

Which diagram represents a single element?

https://xtremepape.rs/

17

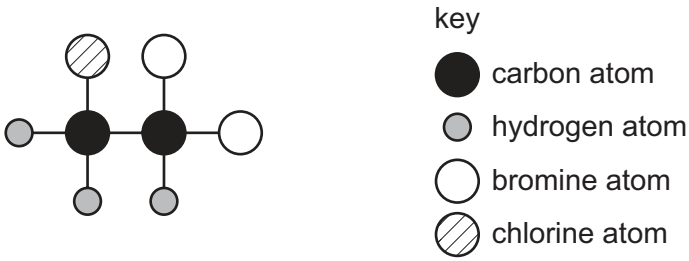

The diagram shows an organic molecule.

What is the formula of the molecule?

A $C_2H_3BrCl_2$ **B** $C_2H_3Br_2Cl$ **C** $C_3H_2BrCl_2$ **D** $C_3H_2Br_2Cl$

18

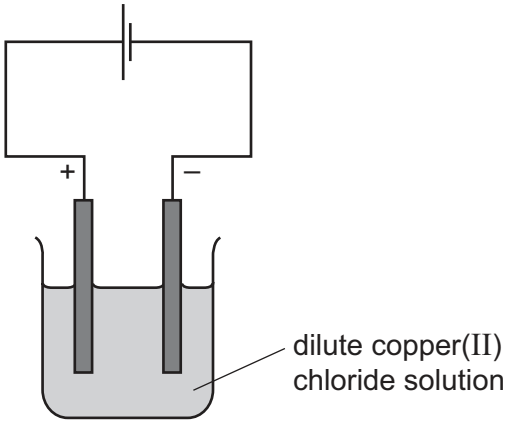

The diagram shows the electrolysis of a dilute solution of copper(II) chloride using inert electrodes.

Which row shows the products formed at each electrode and describes the bonding in copper(II) chloride?

	anode	cathode	type of bonding
A	chlorine	copper	ionic
B	chlorine	hydrogen	covalent
C	oxygen	copper	ionic
D	oxygen	hydrogen	covalent

https://xtremepape.rs/

19 Lime is manufactured by heating limestone.

Lime is used to control the acidity of soil.

Which types of chemical change occur in these two reactions?

	heating limestone	controlling acidity
A	endothermic	oxidation
B	endothermic	neutralisation
C	exothermic	oxidation
D	exothermic	neutralisation

20 Nitrogen from the air is used to manufacture ammonia.

nitrogen + hydrogen → ammonia

Why is a catalyst used in this reaction?

A Nitrogen from the air is not pure.

B Nitrogen is a gas at room temperature.

C Nitrogen is a non-metallic element.

D Nitrogen is not very reactive.

21 When petrol burns in a car engine carbon monoxide, CO, and nitrogen monoxide, NO, are produced.

The gases produced are passed through a catalytic converter.

In the catalytic converter, the carbon monoxide reacts with nitrogen monoxide.

The equation for the reaction is

carbon monoxide + nitrogen monoxide → nitrogen gas + carbon dioxide

Which statement is **not** correct?

A Carbon monoxide is oxidised in the catalytic converter.

B Carbon monoxide is produced by the complete combustion of petrol.

C Nitrogen from the air is oxidised in the car engine.

D Nitrogen monoxide is reduced in the catalytic converter.

https://xtremepape.rs/

22 An unknown aqueous solution is mixed with nitric acid and silver nitrate solution.

A white precipitate is formed.

Which ion is present in the unknown aqueous solution?

A carbonate

B chloride

C nitrate

D sulfate

23 An element is a solid at room temperature and does **not** conduct electricity.

What is the proton number of this element?

A 11 **B** 19 **C** 35 **D** 53

24 Which process does **not** produce carbon dioxide?

A acid reacting with a metal

B acid reacting with sodium carbonate

C complete combustion of methane

D respiration

25 Which anion is present in limestone?

A carbonate CO_3^{2-}

B nitrate NO_3^{-}

C oxide O^{2-}

D sulfate SO_4^{2-}

26 Which method is used to separate petroleum?

A chromatography

B distillation

C filtration

D fractional distillation

© UCLES 2015

https://xtremepape.rs/

27 Ethanol is formed when steam reacts with compound Y.

What is the name and what is the structure of compound Y?

	name	structure
A	ethane	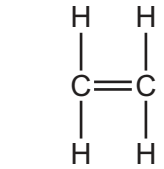
B	ethane	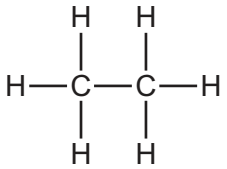
C	ethene	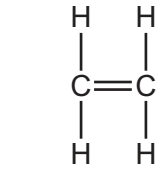
D	ethene	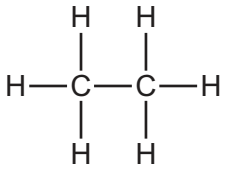

https://xtremepape.rs/

28

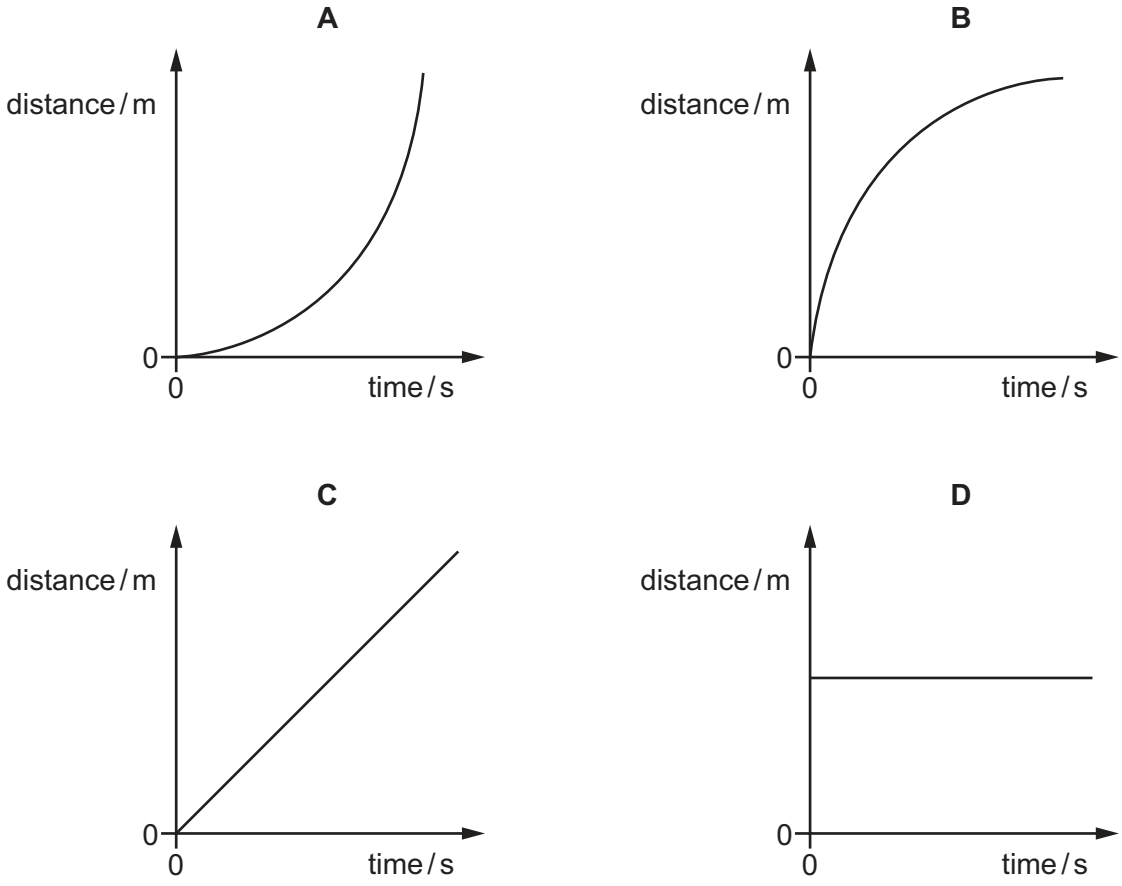

The following are distance / time graphs.

Which graph shows an object moving at constant speed?

29 Which statement about weight is correct?

A Weight and mass are both measured in the same unit.

B Weight is the amount of matter in a body and is measured in kilograms.

C Weight is a force and is measured in kilograms.

D Weight is a force and is measured in newtons.

https://xtremepape.rs/

30

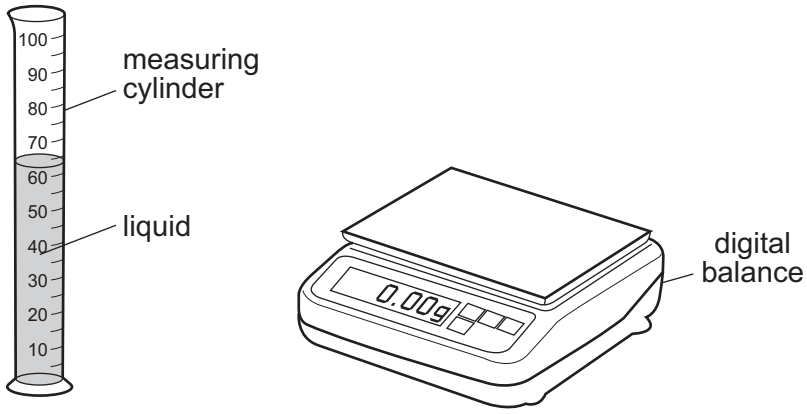

A student pours liquid into a measuring cylinder.

The student records the volume of the liquid from the scale on the measuring cylinder. He then puts the measuring cylinder containing the liquid on a balance and records the mass.

What else needs to be measured before the density of the liquid can be calculated?

A the depth of the liquid in the measuring cylinder

B the mass of the empty measuring cylinder

C the temperature of the liquid in the measuring cylinder

D the volume of the empty measuring cylinder

31 An electric motor is used to lift a container off a ship.

The output power of the motor is changed by changing the time taken to lift the container and by changing the work done in lifting the container.

Which row shows changes that both increase the output power?

	time taken	work done
A	decrease	decrease
B	decrease	increase
C	increase	decrease
D	increase	increase

https://xtremepape.rs/

32 On a warm day, a swimmer climbs out of a swimming pool into the open air and water evaporates from his skin.

As the water evaporates, which molecules escape into the air first and what happens to the average speed of the remaining water molecules?

	first molecules to escape	average speed of the remaining molecules
A	least energetic	decreases
B	least energetic	increases
C	most energetic	decreases
D	most energetic	increases

33 A sample of a solid is heated for 12 minutes and its temperature noted every minute.

The results are shown in the table.

time / min	0	1	2	3	4	5	6	7	8	9	10	11	12
temperature / °C	11.5	16.1	22.1	31.0	31.1	31.1	31.1	31.3	45.0	65.2	66.2	66.3	66.3

How should the sample be described at the end of the 12 minutes?

A all solid

B in the process of melting

C all liquid

D in the process of boiling

34 Food is kept in a loosely-packed cool-box which uses two ice packs to keep it cool.

Where should the ice packs be placed to keep all the food as cool as possible?

A both at the bottom of the box

B both at the top of the box

C one at the front and one at the back of the box

D one on the left and one on the right of the box

https://xtremepape.rs/

35

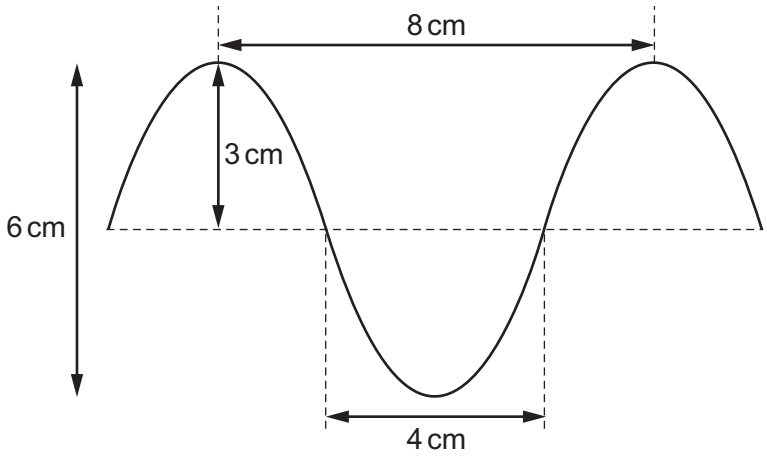

The diagram shows a wave.

What are the amplitude and the wavelength of this wave?

	amplitude / cm	wavelength / cm
A	3	4
B	3	8
C	6	4
D	6	8

36

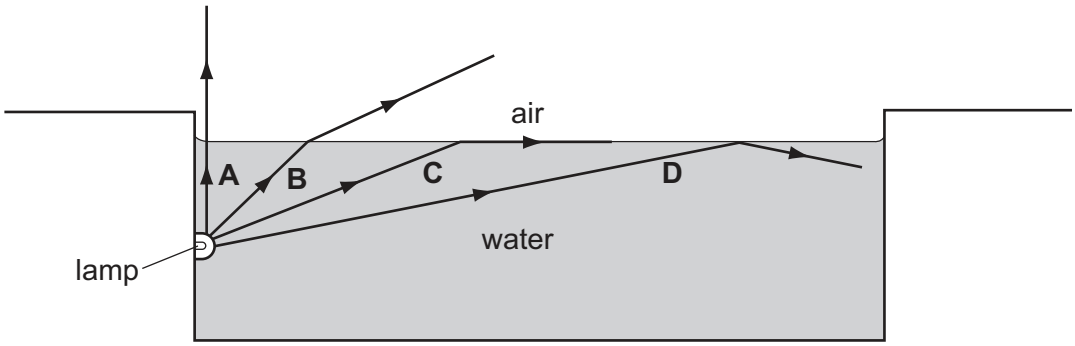

An underwater lamp is used to light a swimming pool.

Rays of light from the lamp hit the water surface at different angles, as shown in the diagram.

Which ray hits the surface at the critical angle?

https://xtremepape.rs/

37 In a test, a car horn is found to be too loud and the pitch of the note is too high.

What information does this give about the amplitude and the frequency of the sound wave produced?

	amplitude	frequency
A	too large	too large
B	too large	too small
C	too small	too large
D	too small	too small

38 A certain electrical appliance is powered from a mains supply.

The appliance normally uses a current of 3 A, but the current briefly rises to 4 A at the instant the appliance is switched on. The cable to the appliance is designed for currents up to 6 A.

A fuse is used to protect the circuit.

What should be the rating of the fuse?

A 1 A **B** 3 A **C** 5 A **D** 13 A

https://xtremepape.rs/

39

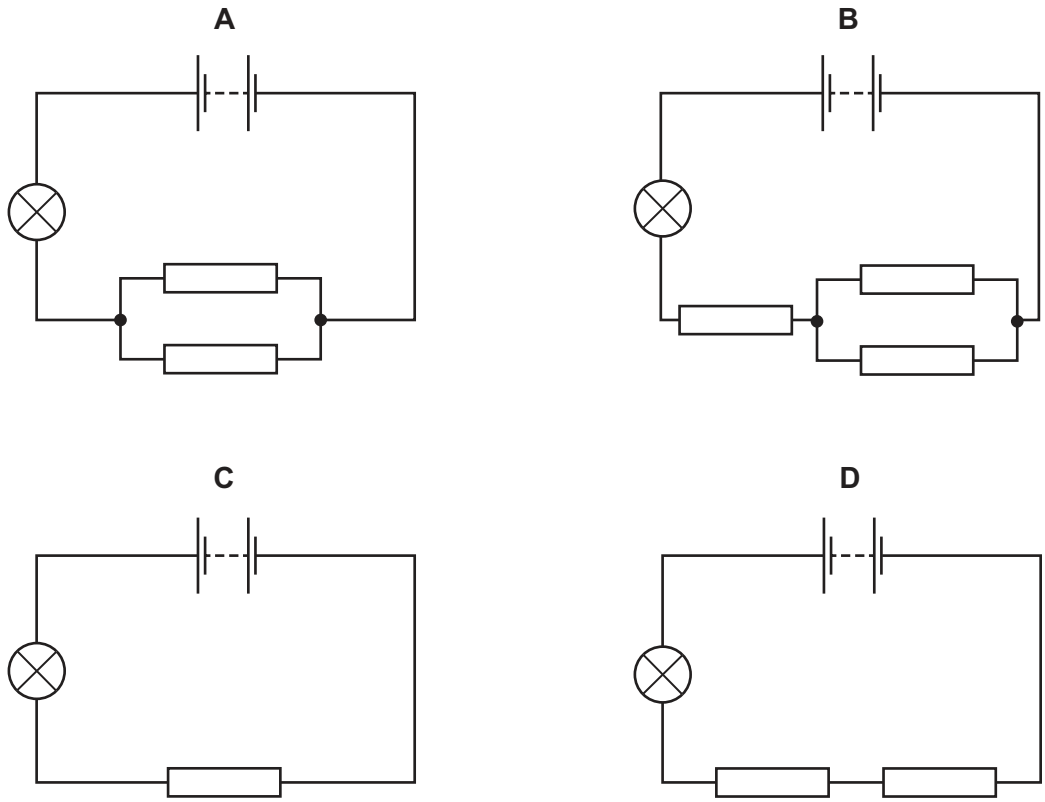

A lamp is connected in four circuits in turn.

The batteries are identical and the resistors are identical.

In which circuit is the lamp brightest?

40 The table compares an atom of carbon-13 and an atom of nitrogen-14.

	carbon-13	nitrogen-14
nucleon number *A*	6	7
proton number *Z*	13	14

A neutral atom of carbon-13 and a neutral atom of nitrogen-14 have the same number of

A electrons.

B ions.

C neutrons.

D protons.

https://xtremepape.rs/

BLANK PAGE

https://xtremepape.rs/

BLANK PAGE

https://xtremepape.rs/

DATA SHEET
The Periodic Table of the Elements

Group I	Group II											Group III	Group IV	Group V	Group VI	Group VII	Group 0
							1 **H** Hydrogen 1										4 **He** Helium 2
7 **Li** Lithium 3	9 **Be** Beryllium 4											11 **B** Boron 5	12 **C** Carbon 6	14 **N** Nitrogen 7	16 **O** Oxygen 8	19 **F** Fluorine 9	20 **Ne** Neon 10
23 **Na** Sodium 11	24 **Mg** Magnesium 12											27 **Al** Aluminium 13	28 **Si** Silicon 14	31 **P** Phosphorus 15	32 **S** Sulfur 16	35.5 **Cl** Chlorine 17	40 **Ar** Argon 18
39 **K** Potassium 19	40 **Ca** Calcium 20	45 **Sc** Scandium 21	48 **Ti** Titanium 22	51 **V** Vanadium 23	52 **Cr** Chromium 24	55 **Mn** Manganese 25	56 **Fe** Iron 26	59 **Co** Cobalt 27	59 **Ni** Nickel 28	64 **Cu** Copper 29	65 **Zn** Zinc 30	70 **Ga** Gallium 31	73 **Ge** Germanium 32	75 **As** Arsenic 33	79 **Se** Selenium 34	80 **Br** Bromine 35	84 **Kr** Krypton 36
85 **Rb** Rubidium 37	88 **Sr** Strontium 38	89 **Y** Yttrium 39	91 **Zr** Zirconium 40	93 **Nb** Niobium 41	96 **Mo** Molybdenum 42	**Tc** Technetium 43	101 **Ru** Ruthenium 44	103 **Rh** Rhodium 45	106 **Pd** Palladium 46	108 **Ag** Silver 47	112 **Cd** Cadmium 48	115 **In** Indium 49	119 **Sn** Tin 50	122 **Sb** Antimony 51	128 **Te** Tellurium 52	127 **I** Iodine 53	131 **Xe** Xenon 54
133 **Cs** Caesium 55	137 **Ba** Barium 56	139 **La** Lanthanum 57 *	178 **Hf** Hafnium 72	181 **Ta** Tantalum 73	184 **W** Tungsten 74	186 **Re** Rhenium 75	190 **Os** Osmium 76	192 **Ir** Iridium 77	195 **Pt** Platinum 78	197 **Au** Gold 79	201 **Hg** Mercury 80	204 **Tl** Thallium 81	207 **Pb** Lead 82	209 **Bi** Bismuth 83	209 **Po** Polonium 84	210 **At** Astatine 85	222 **Rn** Radon 86
223 **Fr** Francium 87	226 **Ra** Radium 88	227 **Ac** Actinium 89 †															

140 **Ce** Cerium 58	141 **Pr** Praseodymium 59	144 **Nd** Neodymium 60	147 **Pm** Promethium 61	150 **Sm** Samarium 62	152 **Eu** Europium 63	157 **Gd** Gadolinium 64	159 **Tb** Terbium 65	162 **Dy** Dysprosium 66	165 **Ho** Holmium 67	167 **Er** Erbium 68	169 **Tm** Thulium 69	173 **Yb** Ytterbium 70	175 **Lu** Lutetium 71
232 **Th** Thorium 90	231 **Pa** Protactinium 91	238 **U** Uranium 92	237 **Np** Neptunium 93	244 **Pu** Plutonium 94	243 **Am** Americium 95	247 **Cm** Curium 96	247 **Bk** Berkelium 97	251 **Cf** Californium 98	252 **Es** Einsteinium 99	257 **Fm** Fermium 100	258 **Md** Mendelevium 101	259 **No** Nobelium 102	260 **Lr** Lawrencium 103

*58-71 Lanthanoid series
†90-103 Actinoid series

Key

a
X
b

a = relative atomic mass
X = atomic symbol
b = proton (atomic) number

The volume of one mole of any gas is 24 dm^3 at room temperature and pressure (r.t.p.).

To avoid the issue of disclosure of answer-related information to candidates, all copyright acknowledgements are reproduced online in the Cambridge International Examinations Copyright Acknowledgements Booklet. This is produced for each series of examinations and is freely available to download at www.cie.org.uk after the live examination series.

© UCLES 2015

https://xtremepape.rs/